SUBJEK : DUNIA SAINS DAN TEKNOLOGI

NAMA : .....
TAHUN :1.....

JAWAB SEMUA SOALAN

Tandakan (/) pada benda hidup dan (X) pada benda bukan hidup

1.

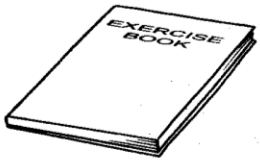

2.

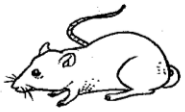

3.

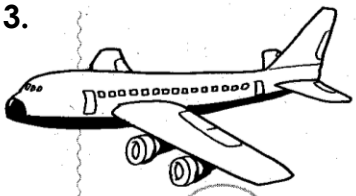

4.

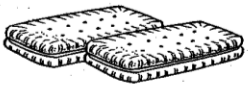

5.

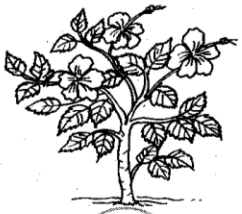

6.

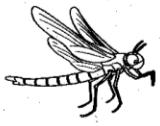

7.

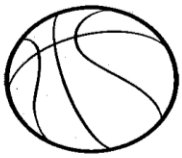

8.

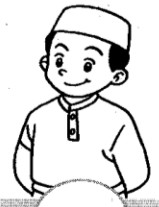

9.

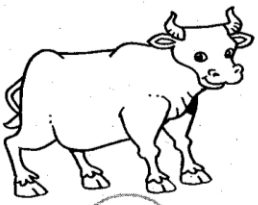

10.

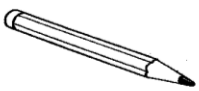

11.

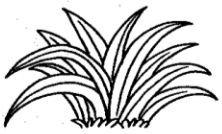

12.

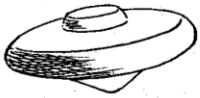

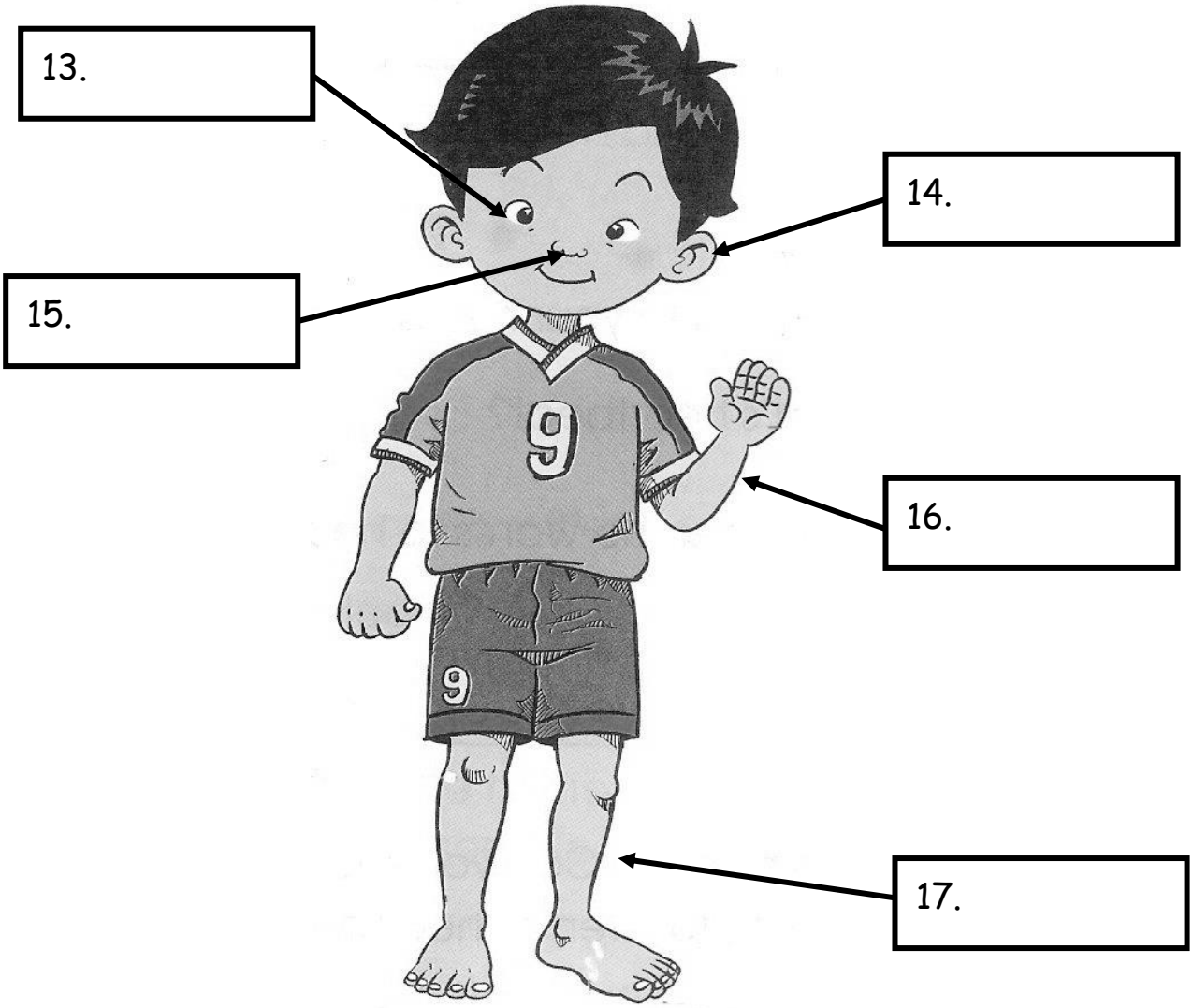

Isikan tempat kosong dengan jawapan yang betul.

Telinga	Kaki	Tangan	Mata	Hidung

Padankan gambar dengan jawapan yang betul.

Contoh

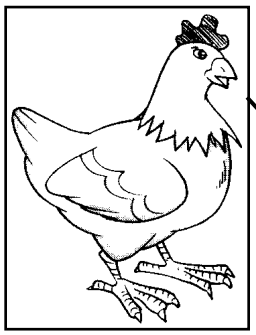

siput

katak

ayam

ikan

rama-rama

ular

18.

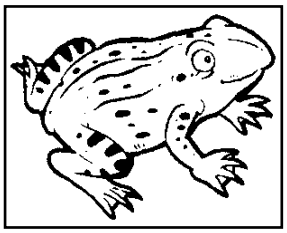

19.

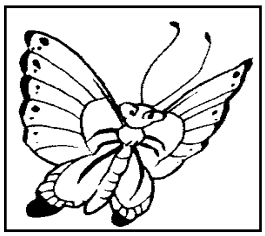

20.

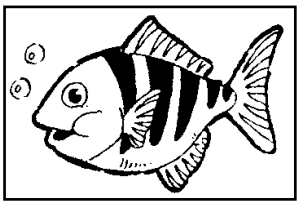

21.

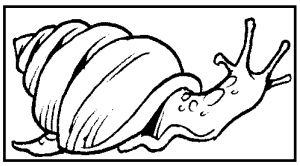

22.

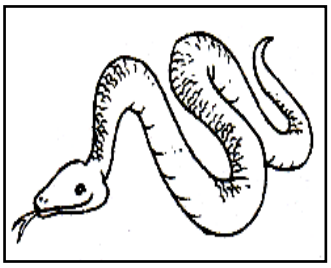

Tuliskan nama haiwan berdasarkan gambar.

23. 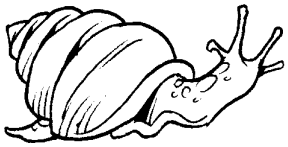	24. 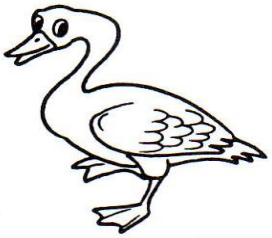
s _ p _ t	i _ _ k
25. 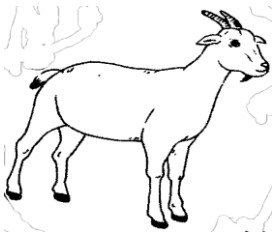	26. 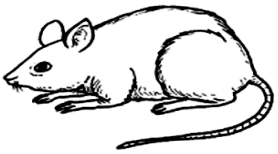
k a _ b i _ g	t i _ _ s

Padankan gambar tumbuhan dengan namanya.

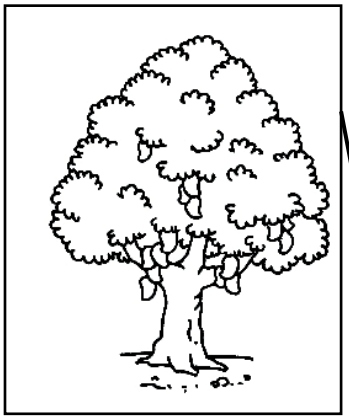

27.

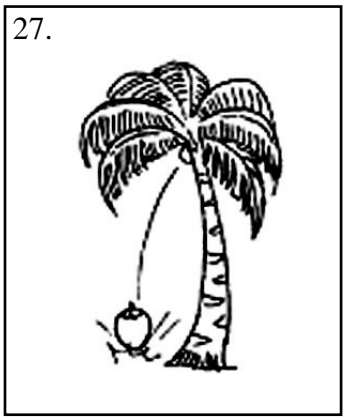

28.

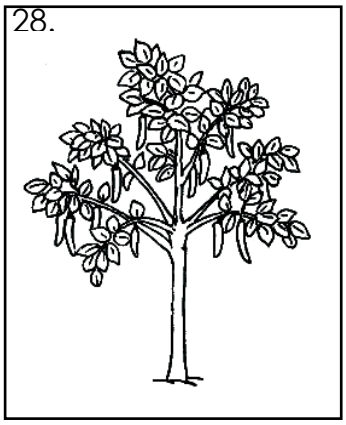

pokok keembung

pokok kelapa

pokok nanas

pokok mangga

pokok durian

pokok cili

29.

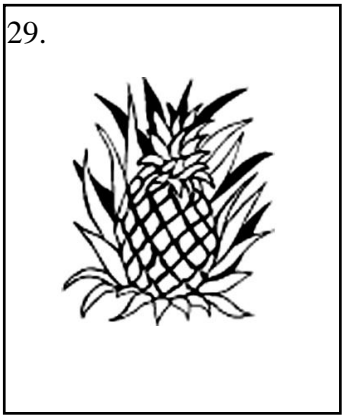

30.

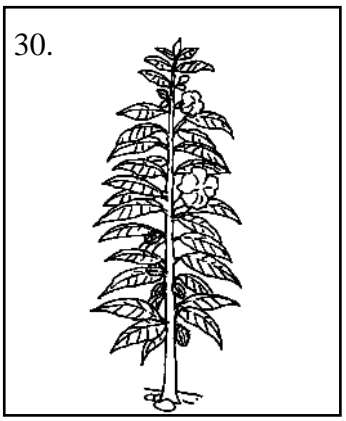

31.

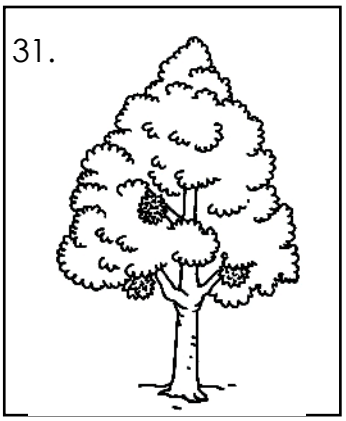

Bulatkan bahagian tubuh yang digunakan untuk :

lihat

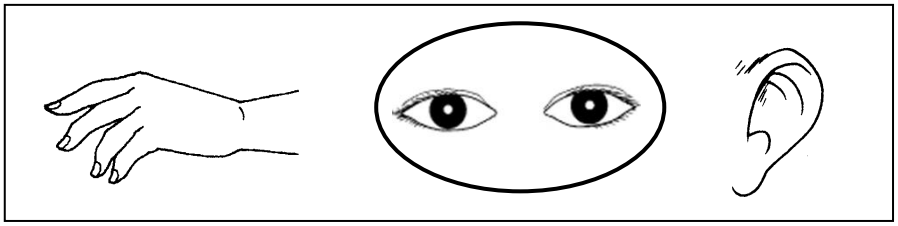

32 hidu

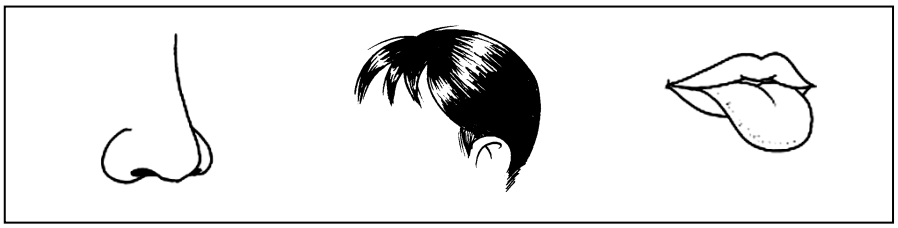

33.

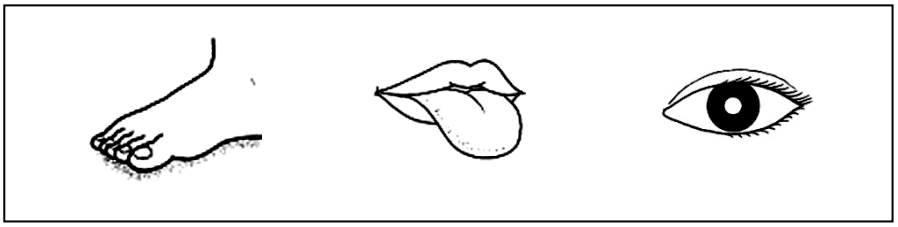

rasa

34.

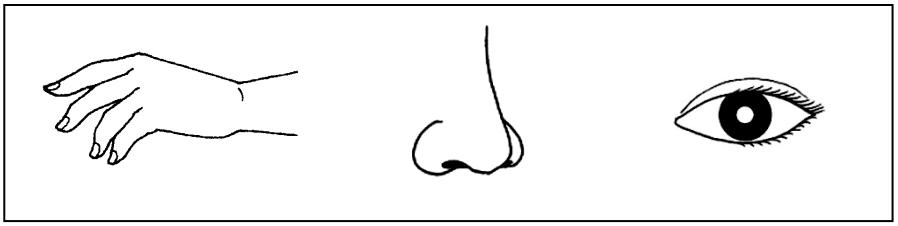

sentuh

35.

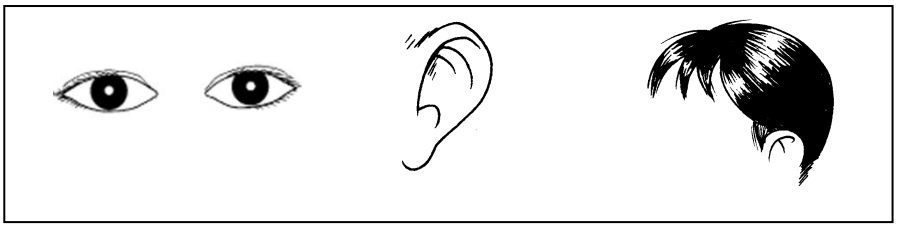

dengar

Pilih dan tuliskan jawapan yang sesuai dengan ciri-ciri benda hidup.

membesar	membiak	bernafas
air	bergerak	makanan

36.

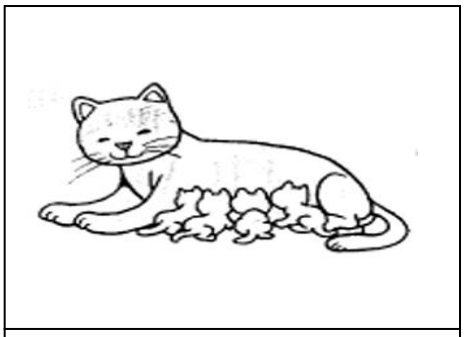

37.

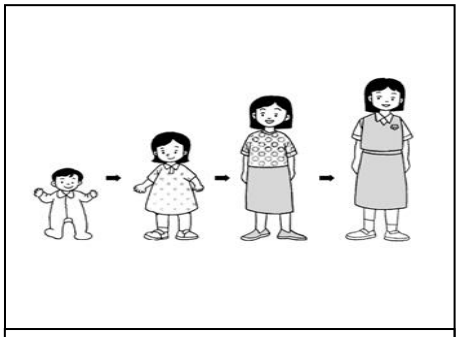

38.

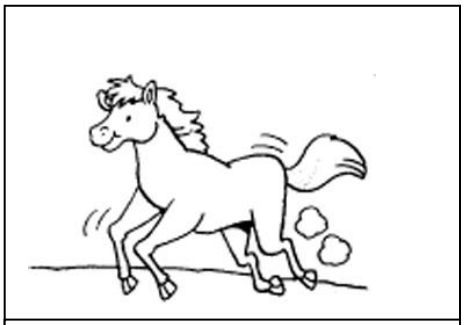

39.

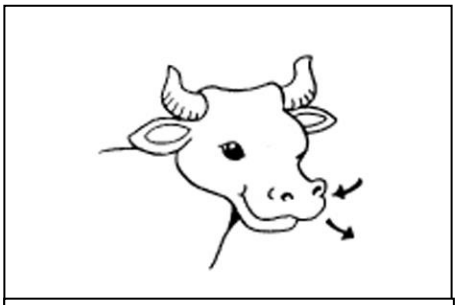

40.

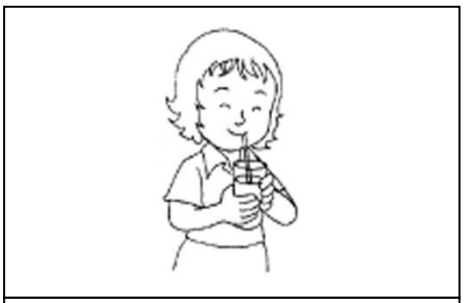

41.

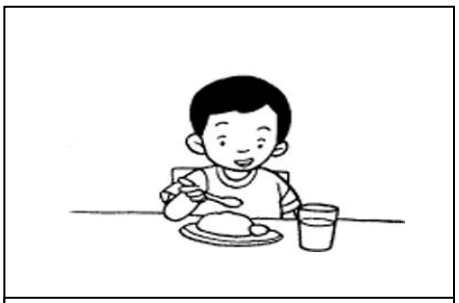

Isikan tempat kosong dengan perkataan yang sesuai

melihat	merasa	menghidu	berjalan
mendengar	menyentuh	makan dan minum	

42 Saya menggunakan 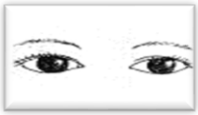 untuk _____

43 Abu menggunakan 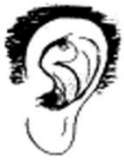 untuk _____

44 Meena menggunakan 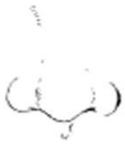 untuk _____

45 Chong menggunakan 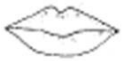 untuk _____

46 Lina menggunakan 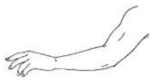 untuk _____

47 Irene menggunakan 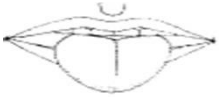 untuk _____

48 Muthu menggunakan 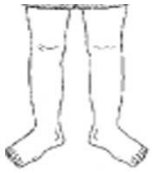 untuk _____

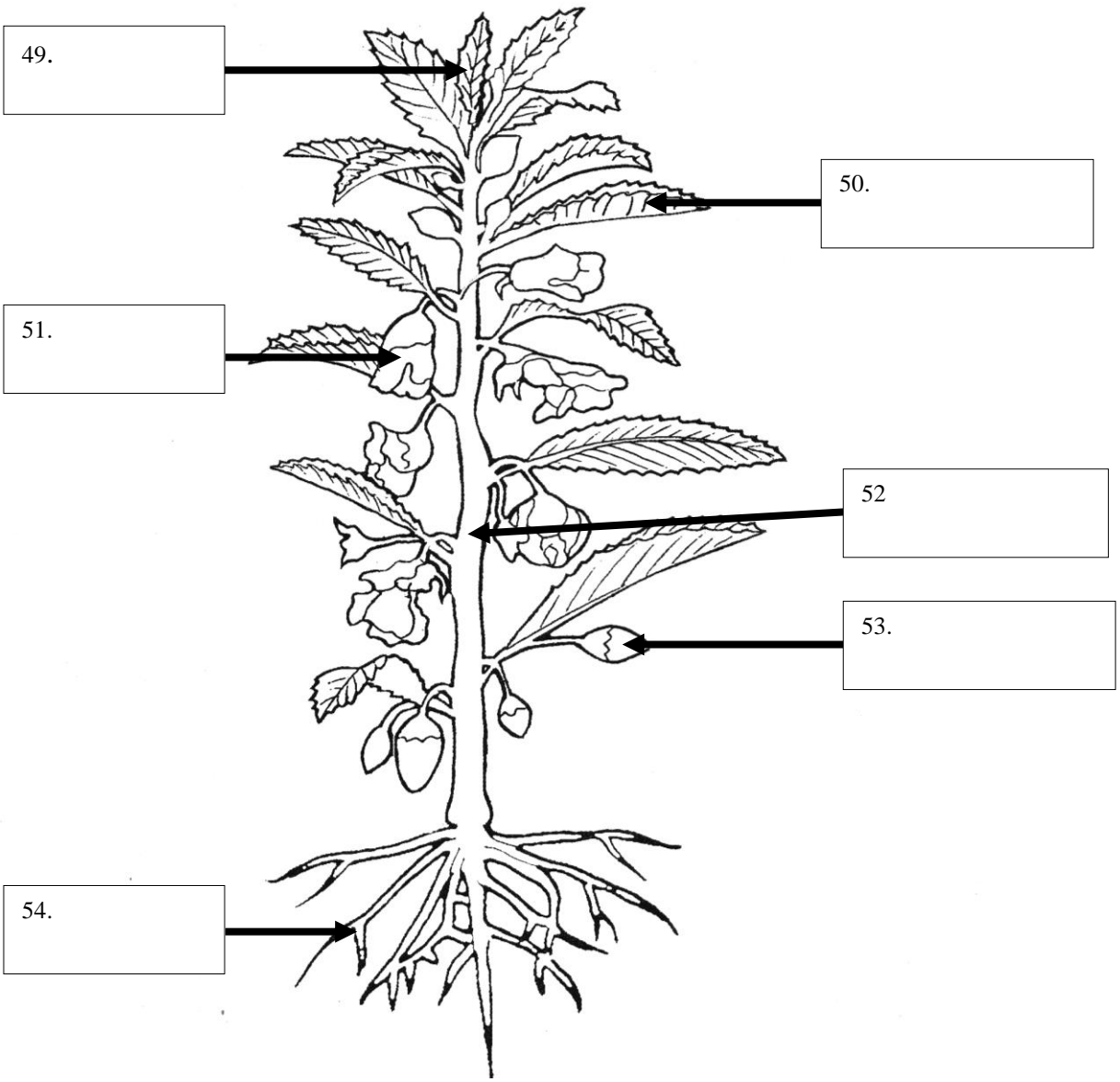

Namakan bahagian tumbuhan di bawah.

akar	daun	buah	pucuk	batang	bunga

DST (T1)
B2D5E1 – E2

Arahan : i) Warnakan bentuk yang berbeza.

55.

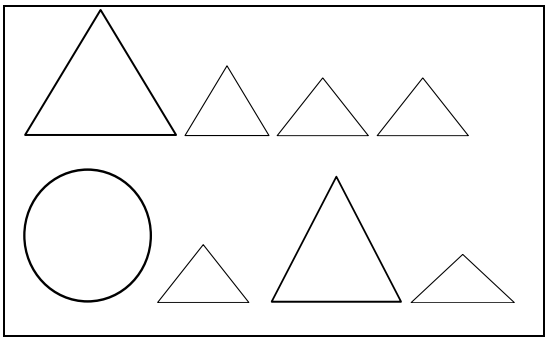

56.

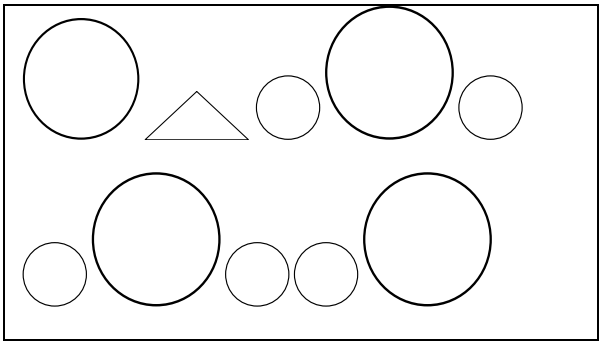

57.

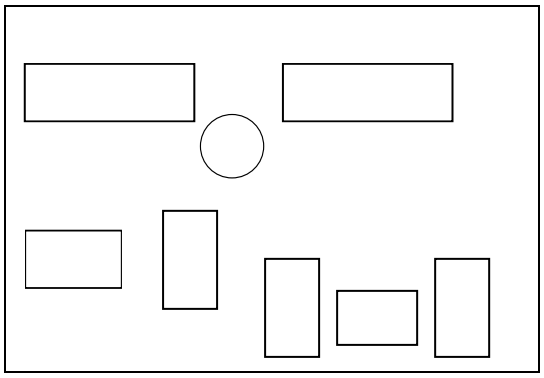

58.

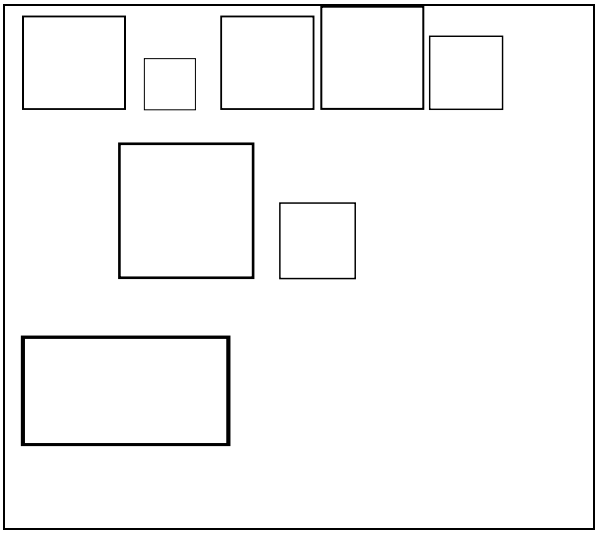

ii) Warnakan merah pada bentuk yang bersaiz besar.

59. 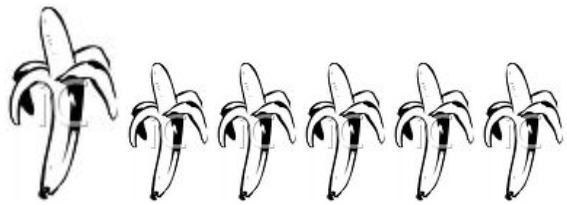	60. 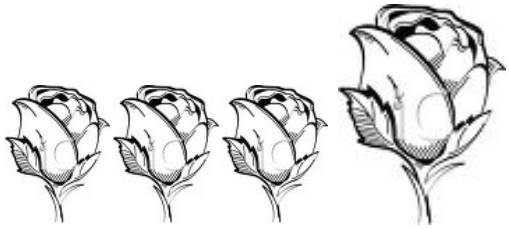
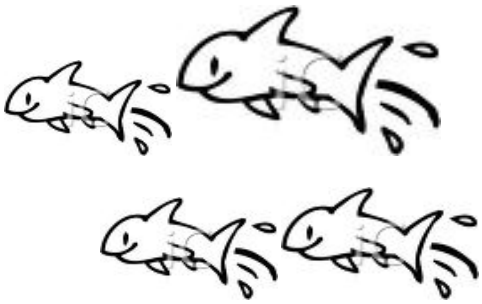	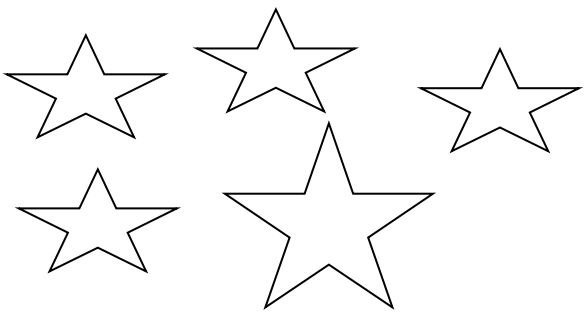

Arahan : A. Bulatkan objek yang berbau.

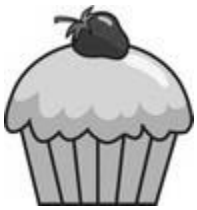
Kek

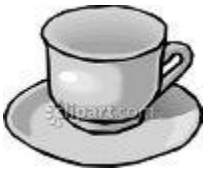
cawan dan piring

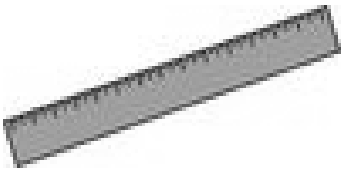
pembaris

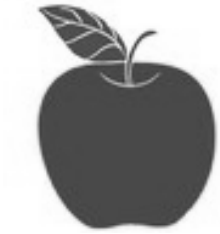
epal

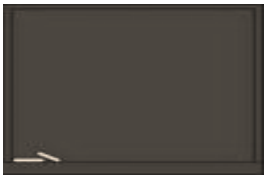
Papan hitam

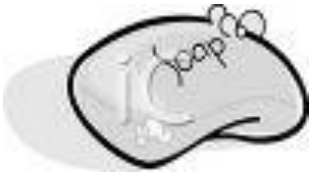
sabun mandi

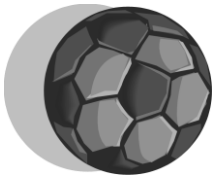
bola

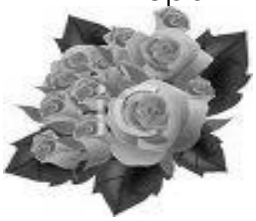
bunga

Senaraikan nama objek yang berbau di atas :

61. ..... 62. .....

63. ..... 64. .....

65.

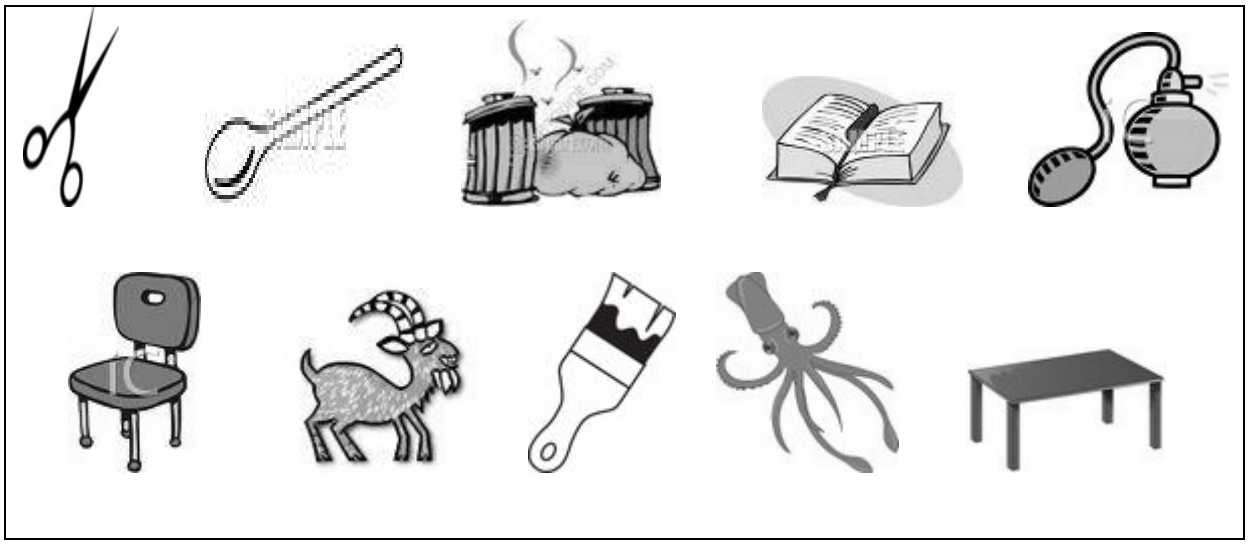

Tandakan pangkah (x) objek yang tidak berbau.

DST (T1)
B3D2E1

Lihat gambar haiwan di bawah.
Tandakan (/)pada persamaan dan tandakan (X) pada perbezaan haiwan berikut. (Soalan 66 – 69)

Haiwan	Berkaki	Paruh	Ekor	Sayap	Sirip
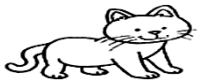					
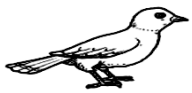					
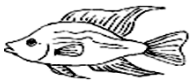					
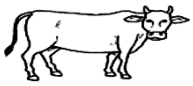					

DST (T1)
B3D3E1

Tandakan (/) pada ciri-ciri tumbuhan di bawah:
(Soalan 70 – 75)

Tumbuhan	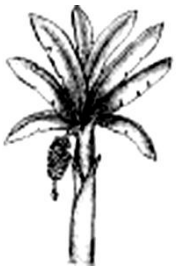 Pokok Pisang	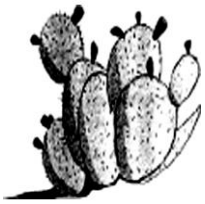 Pokok Kaktus
Berbuah		
Tidak Berbuah		
Berbunga		
Tidak berbunga		
Berdaun		
Berduri		

DST (T1)
B3D4E3

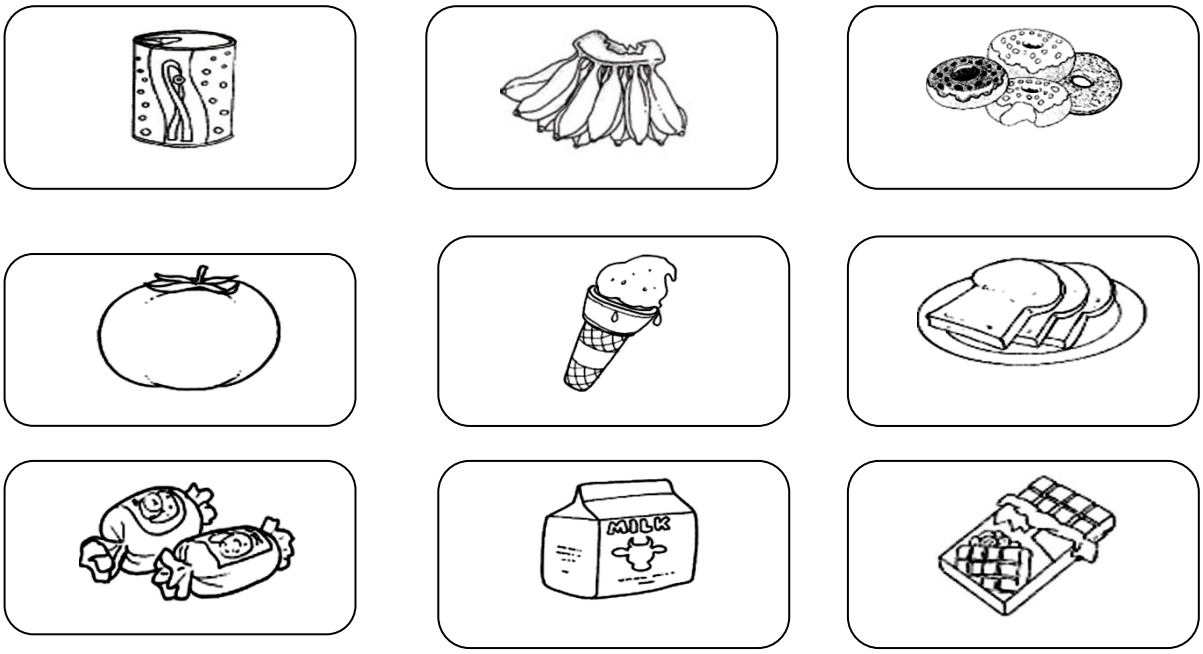

Warnakan makanan atau minuman yang memudaratkan kesihatan jika diambil berlebihan setiap hari. (Soalan 76 – 80)

Lihat gambar haiwan di bawah.
Tandakan (/)atau tandakan (X) pada keadaan permukaan objek berikut berdasarkan deria sentuh. (Soalan 81 – 84)

DST (T1)
B3D4E4

Objek	Kasar	Licin	Keras	Lembut
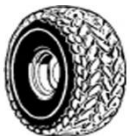				
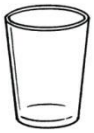				
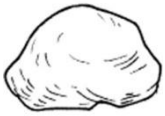				
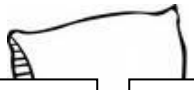				

DST (T1)
B3D4E5

DST (T1)
B4D4E5

Padankan kepentingan bunyi-bunyi berikut.

85.

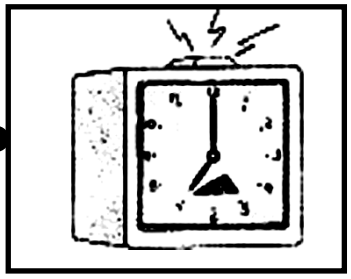

Kes kecemasan dan beri laluan.

86.

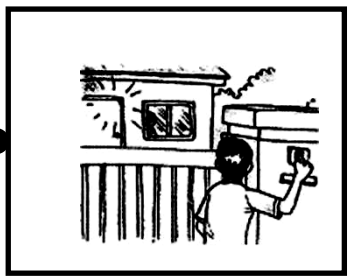

Masa untuk bangun tidur.

87.

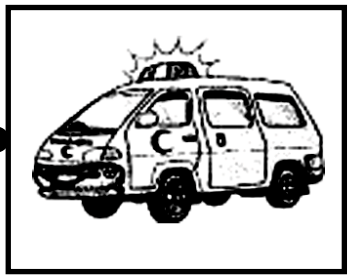

Waktu persekolahan tamat.

88.

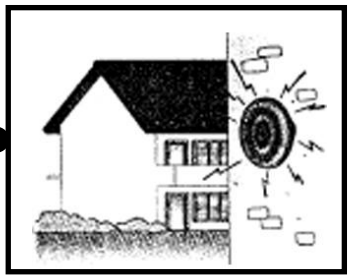

Memberitahu tetamu datang.

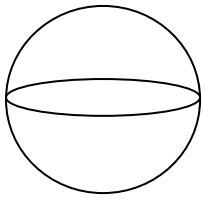

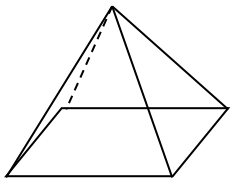

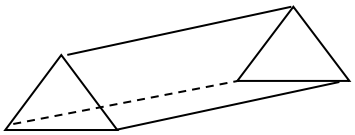

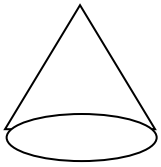

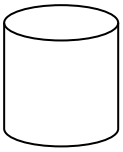

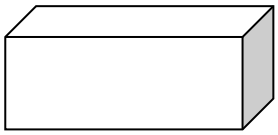

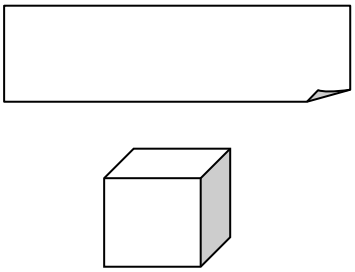

Namakan dan tulis bentuk-bentuk asas bongkah di bawah. (Soalan 89 – 95)

kubus	silinder	sfera	piramid
kon	kuboid	prisma	

DST (T1)
B4D2E1

Tandakan (_/) bagi bahagian tubuh yang menunjukkan persamaan.

96. 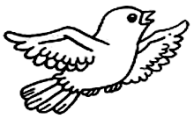	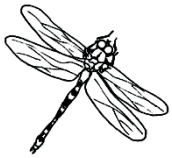	Ada paruh	
		Ada sayap	
97. 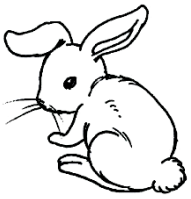	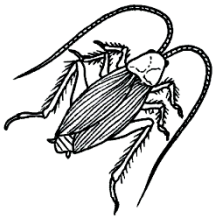	Ada mata	
		Ada sesungut	
98. 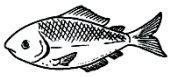	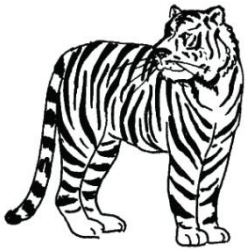	Ada ekor	
		Ada sirip	
99. 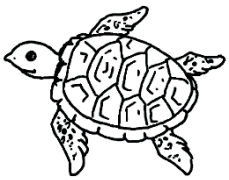	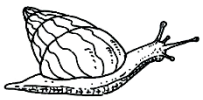	Ada sayap	
		Ada cangkerang	
100. 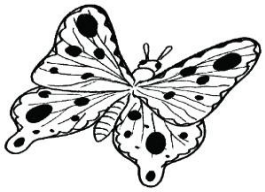	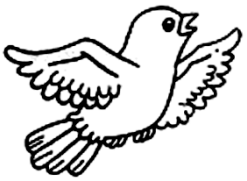	Ada kaki	
		Ada sayap	

DST (T1)
B4D3E1

Tuliskan persamaan antara pasangan tumbuhan berikut.
(Murid boleh memberikan lebih daripada satu jawapan bagi setiap soalan)

batang	dahan	bunga	daun	buah

1.

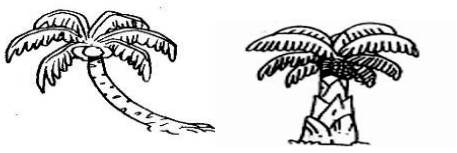

_____

2.

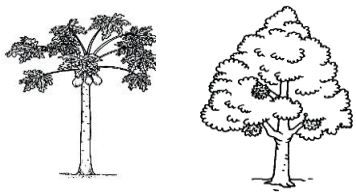

_____

3.

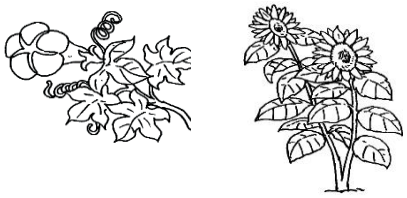

_____

4.

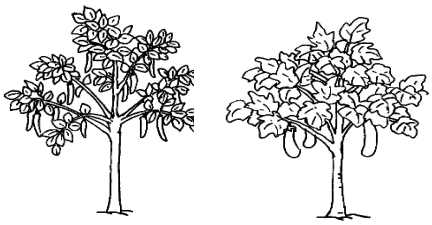

_____

DST (T1)
B5D6E1

Anda perlu timbulkan objek yang tenggelam dan tenggelamkan objek yang timbul. Lukiskan gabungan objek tersebut.

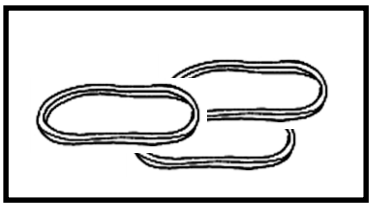

Getah

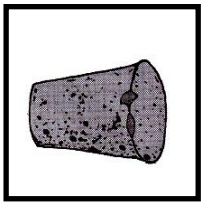

Gabus

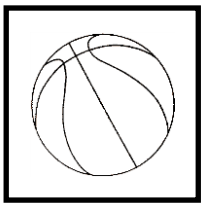

Bola

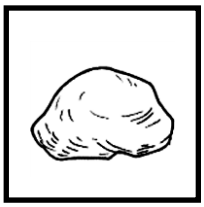

Batu

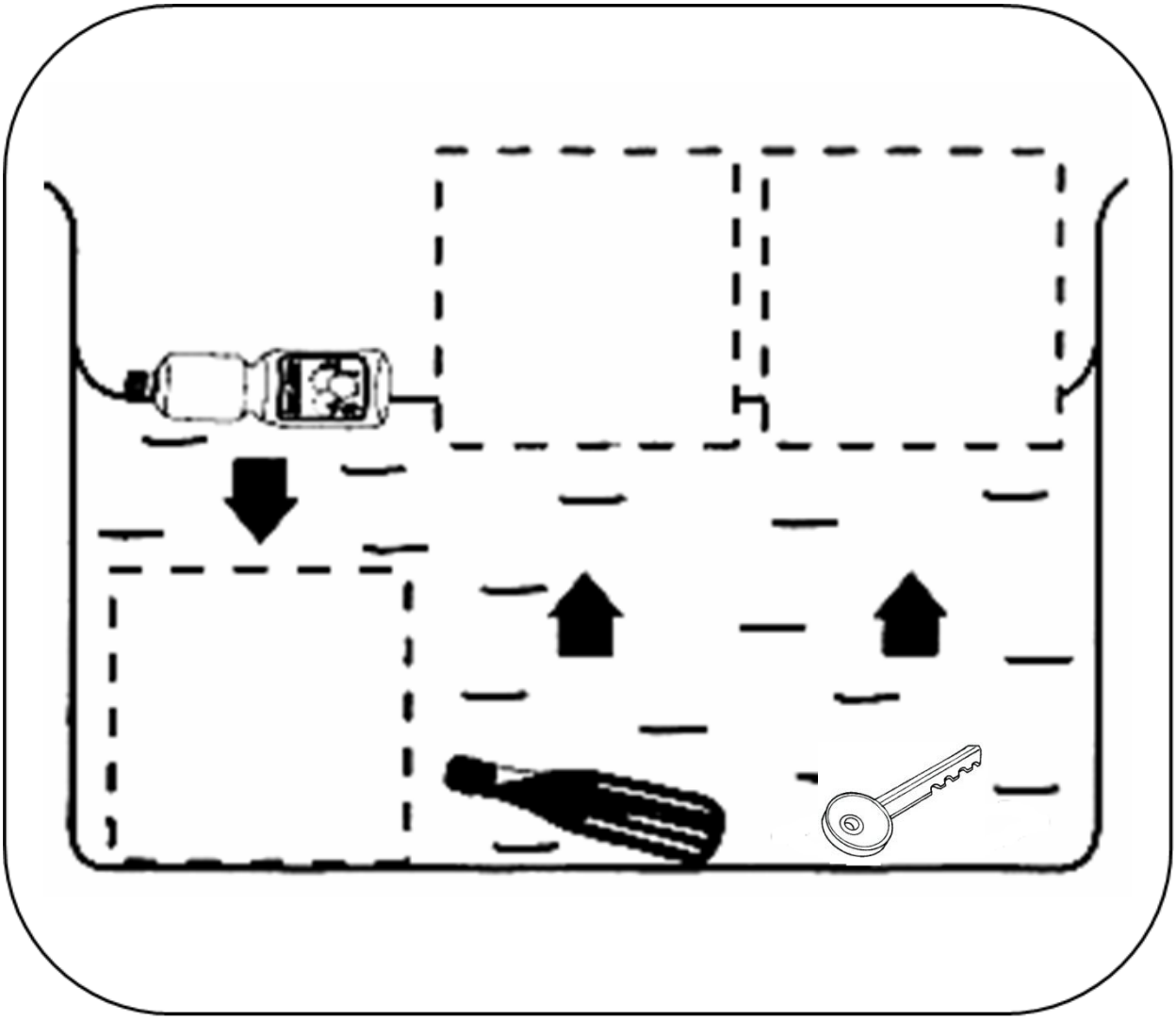

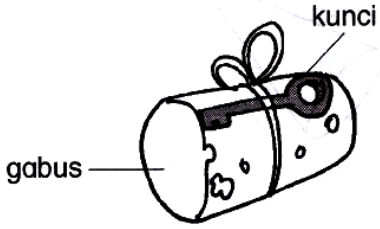

Apakah yang akan terjadi jika objek-objek ini dimasukkan ke dalam sebuah besen berisi air? Tuliskan 'tenggelam' atau 'timbul'.

kunci

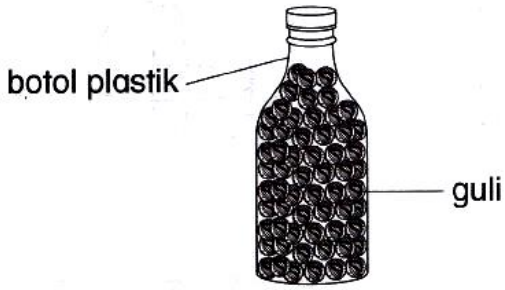

gabus

botol plastik

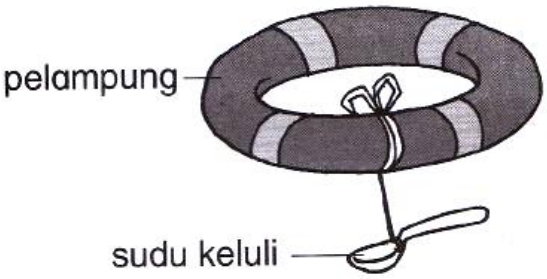

guli

pelampung

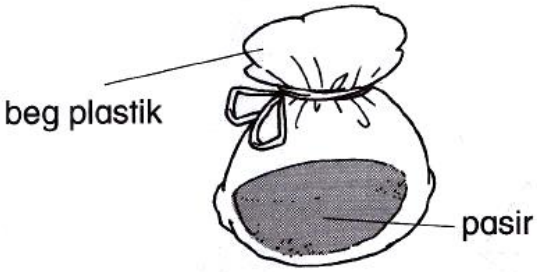

sudu keluli

beg plastik

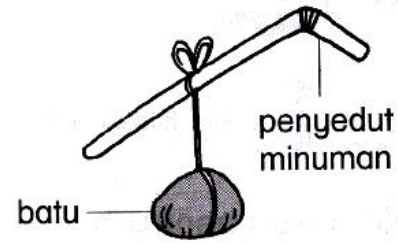

pasir

penyedut minuman

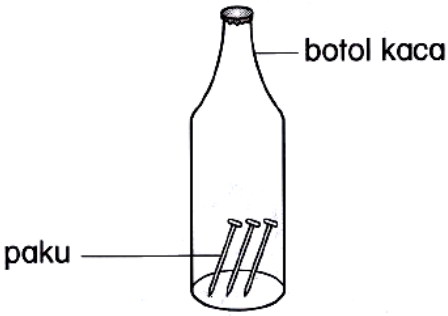

batu

botol kaca
paku