UJIAN PERTENGAHAN TAHUN 2017

SAINS

TAHUN 1

NAMA : _____

KELAS : _____

TARIKH : _____

Warnakan hijau untuk benda hidup dan Warnakan kuning untuk benda bukan hidup.

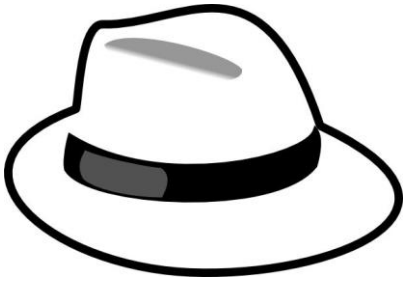	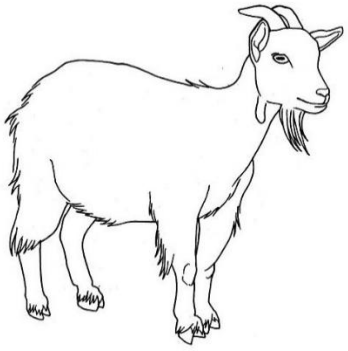
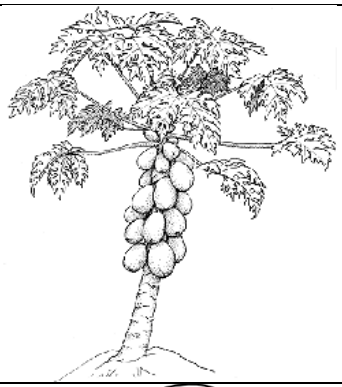	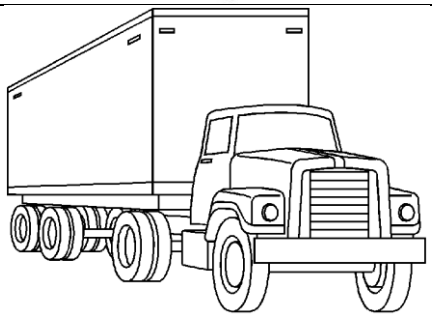
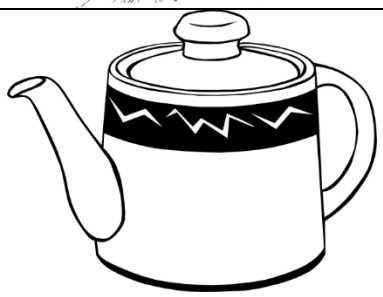	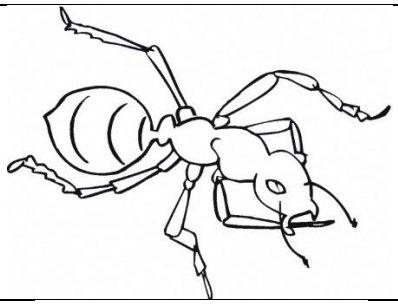
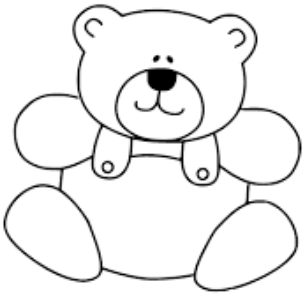	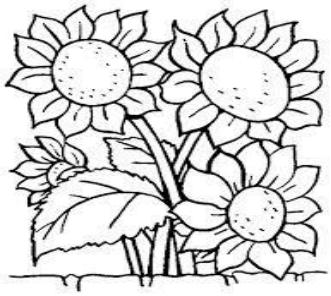
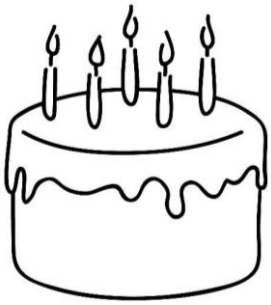	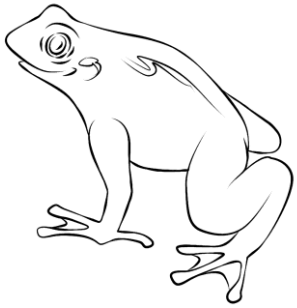

Bulatkan ciri-ciri benda hidup yang betul.

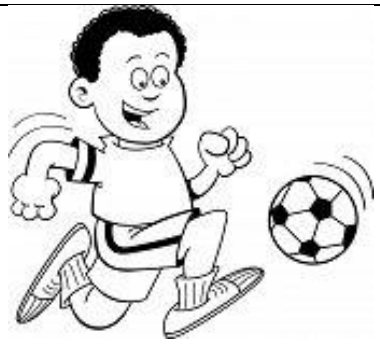 bergerak membiak	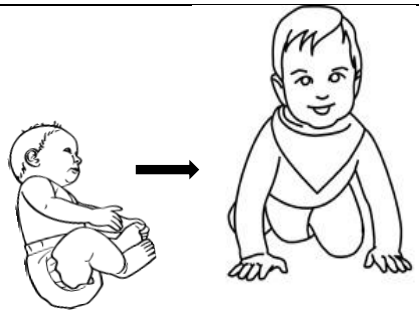 membesar bernafas	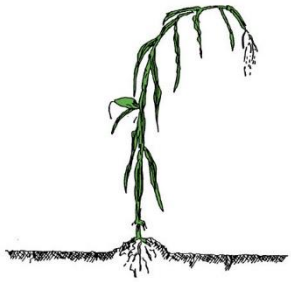 perlukan air perlu makanan

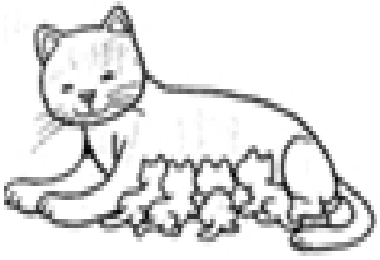 membiak bergerak	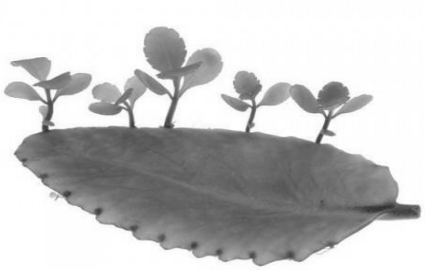 membiak bergerak	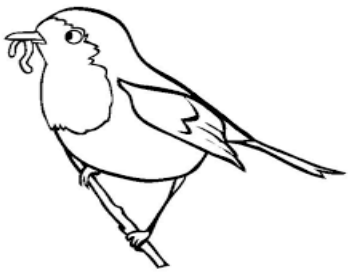 bergerak perlu makanan

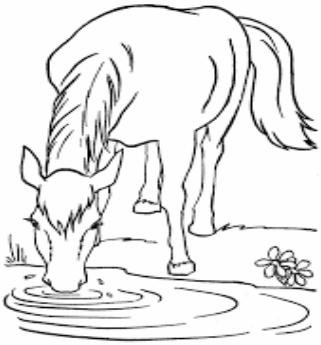 perlukan air bergerak	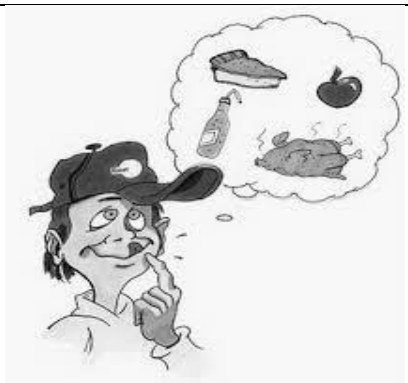 membiak perlu makanan	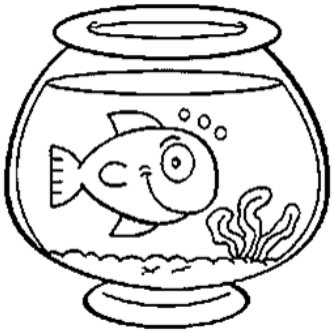 bernafas membiak

<u>Tuliskan ciri benda hidup yang tepat</u>.

membiak	membesar	bergerak	bernafas
perlukan makanan		perlukan air	

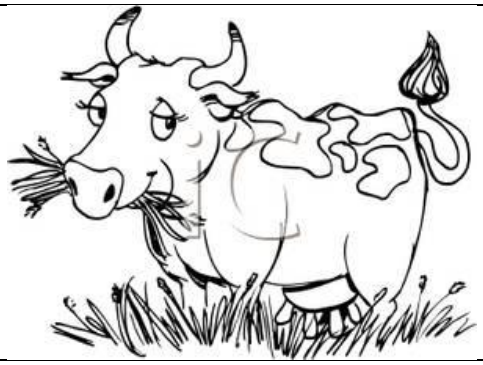	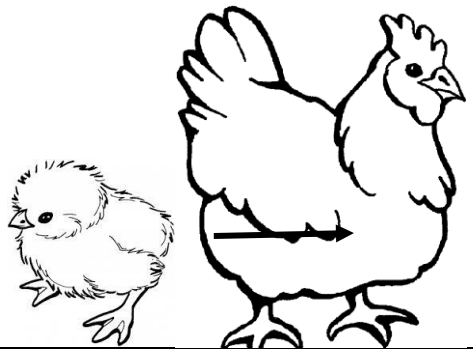

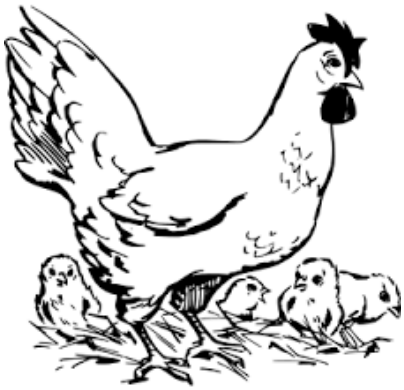	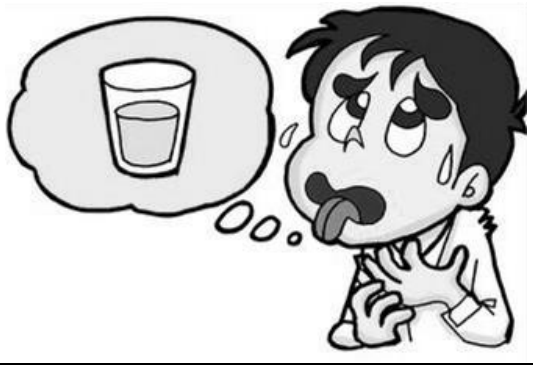

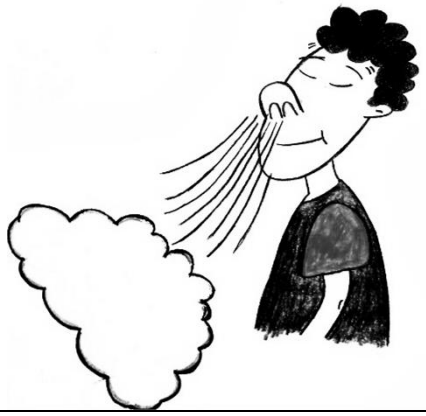	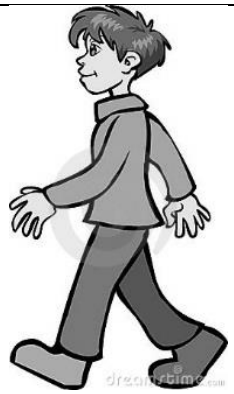

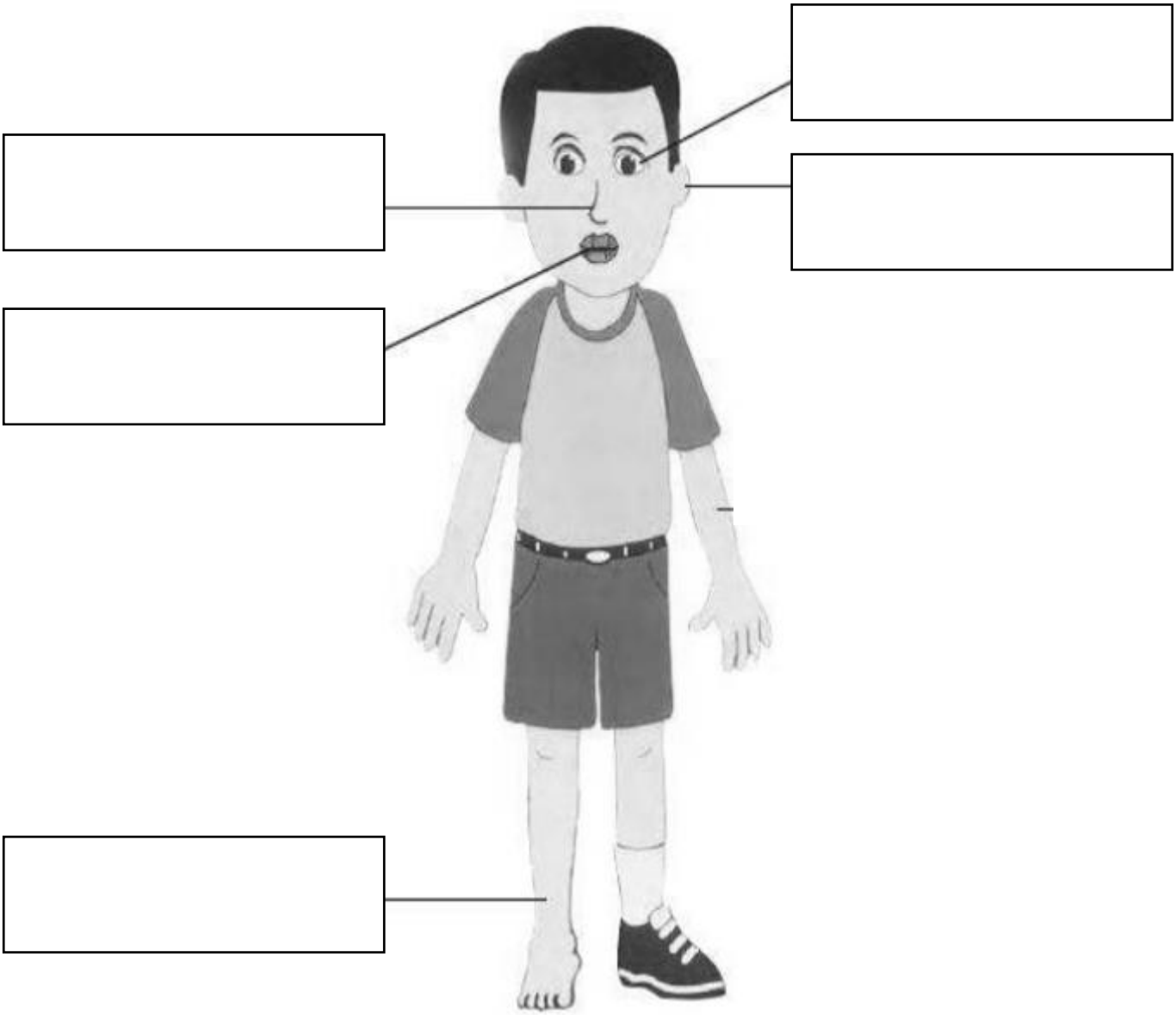

Labelkan anggota badannya.

mata	kaki	mulut	telinga	hidung

Apakah fungsinya ?

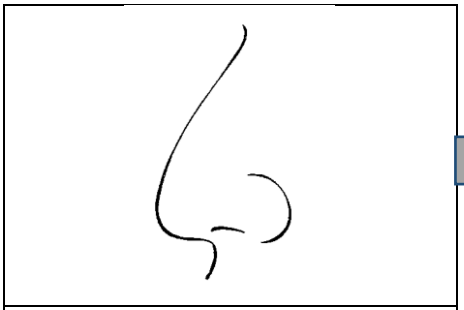

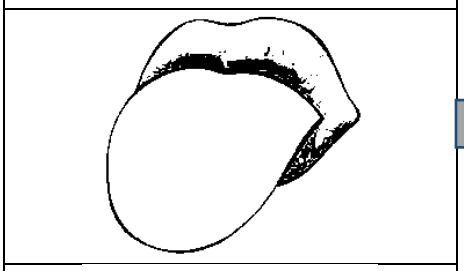

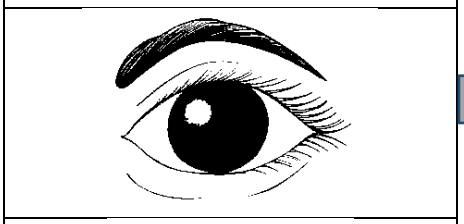

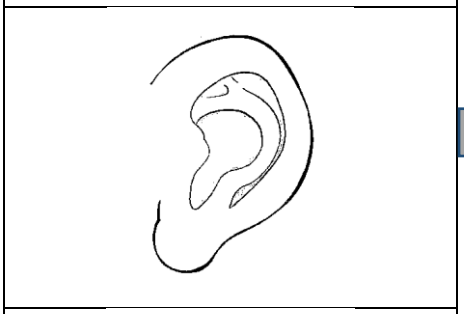

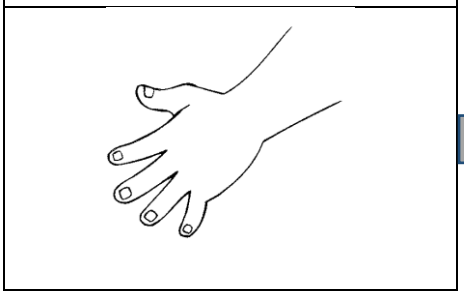

mendengar

menghidu

merasa

melihat

menyentuh

Hari: _____ Tarikh: _____

Lengkapkan dengan huruf yang sesuai. B1DS3E1

Skor /9

1 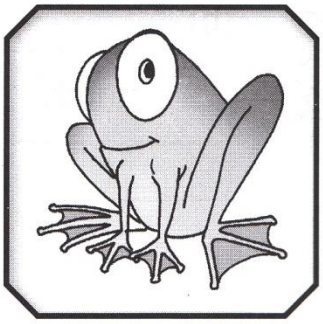

K		t		

2 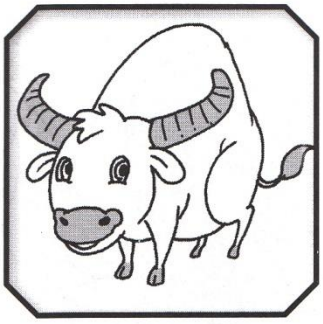

		r	b		

3 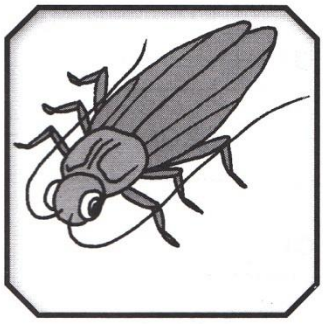

L				s

4 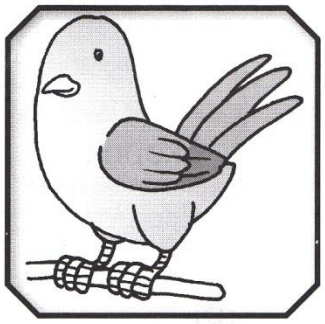

B				n	

5 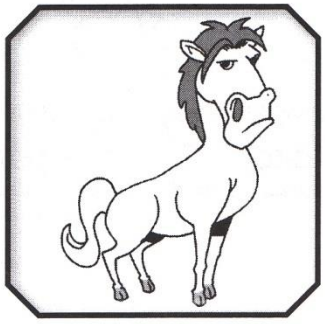

		d	

6 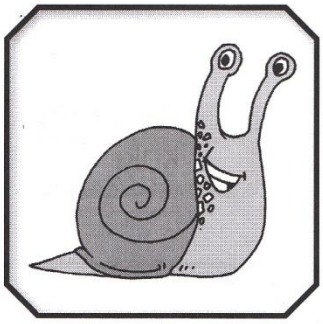

S		p		

7 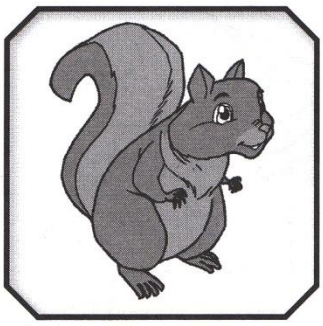

T	u			i

8 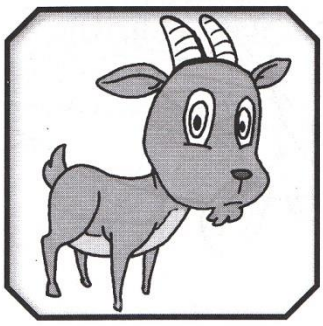

K		m		i		

9 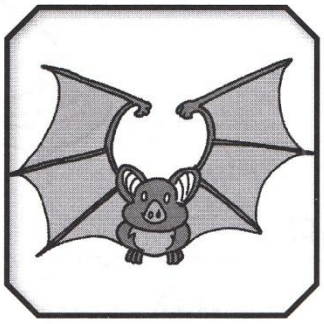

K		l			a	

Hari: _____ Tarikh: _____

Namakan bahagian-bahagian tubuh haiwan ini. B2DS3E1

Skor /16

1

(a) _____

(b) _____

(c) _____

(d) _____

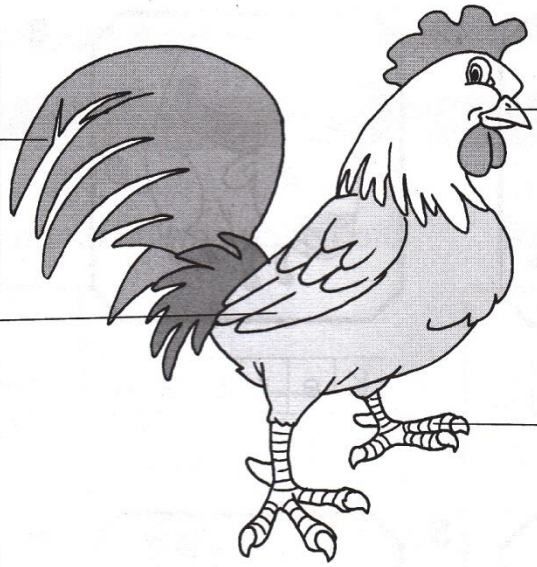

kaki | ekor | paruh | kepak

2

(a) _____

(b) _____

(c) _____

(d) _____

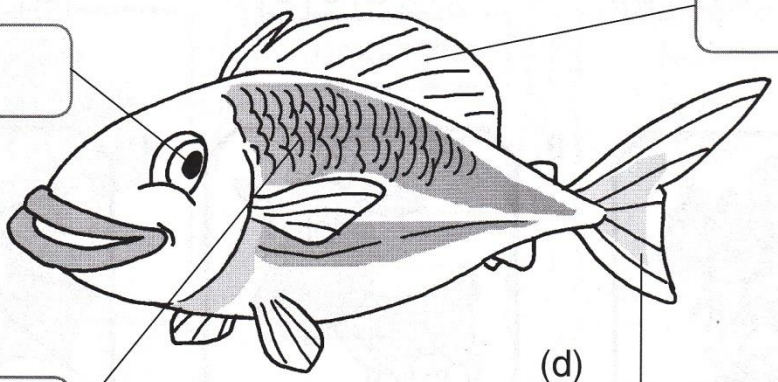

sisik | mata | ekor | sirip

Hari: _____ Tarikh: _____

3

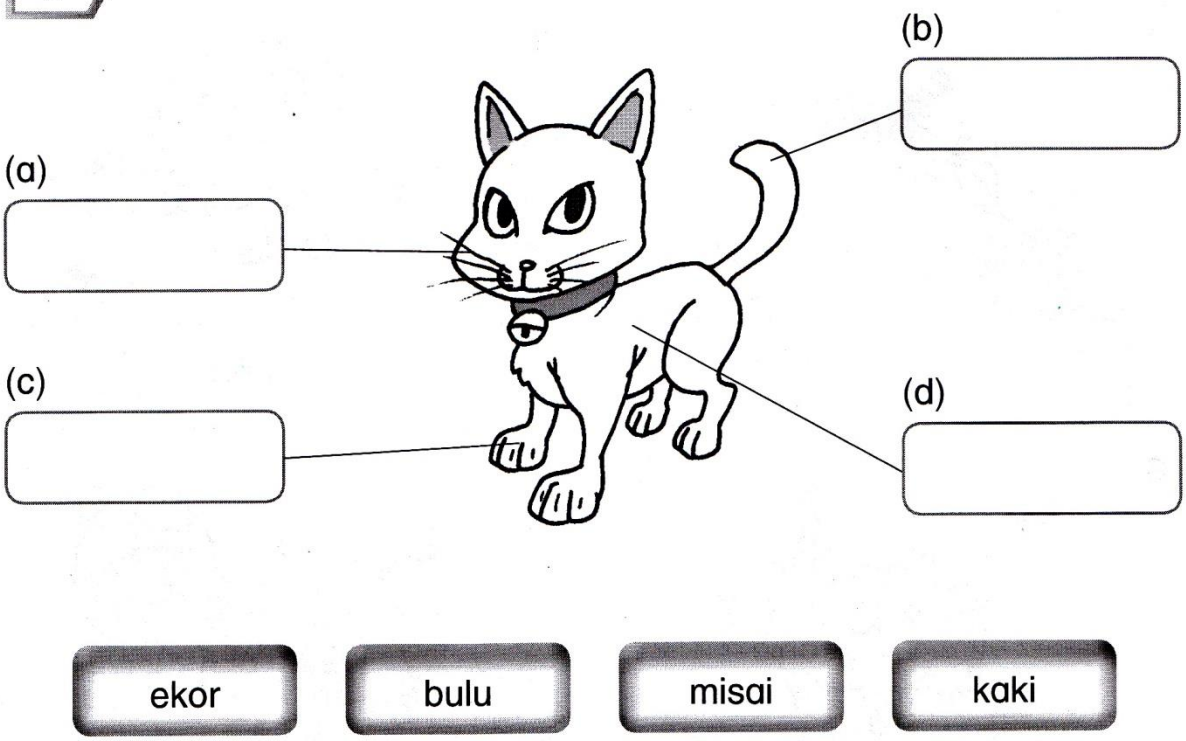

4

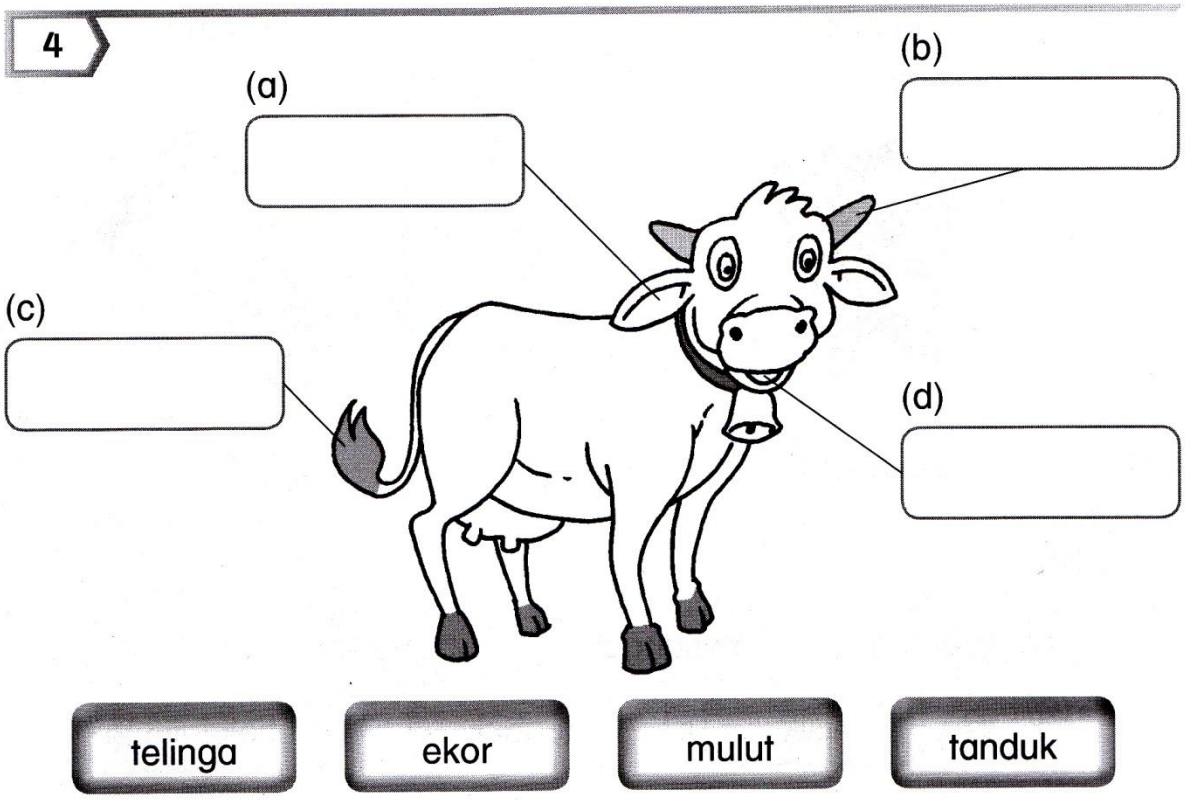

Hari: _____ Tarikh: _____

Namakan bahagian-bahagian haiwan ini. B2DS3E1

Skor /6

1

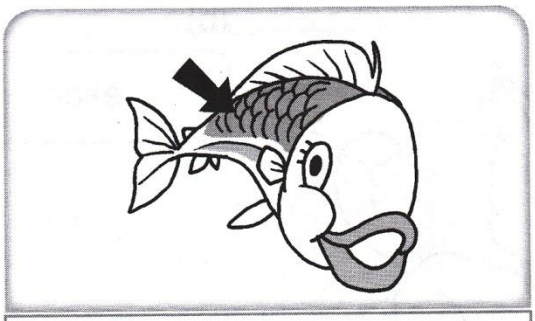

2

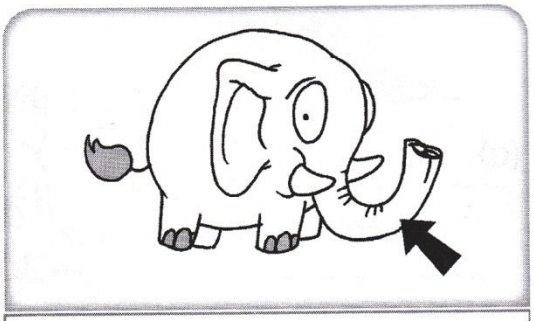

3

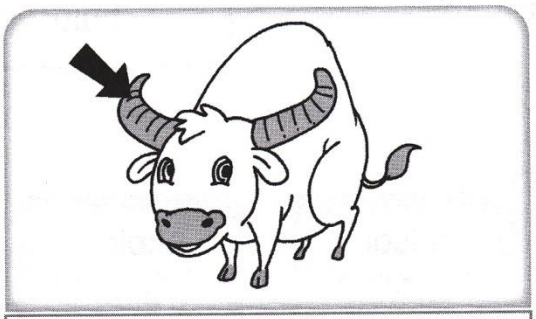

4

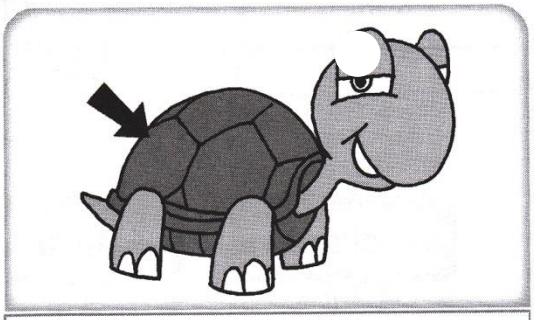

5

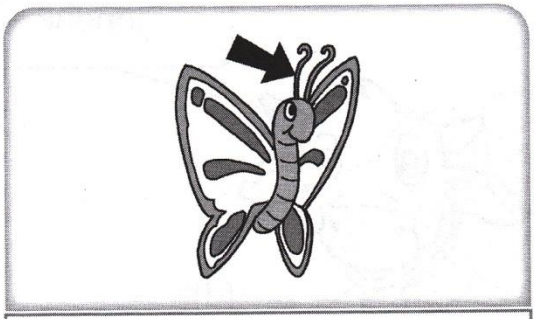

6

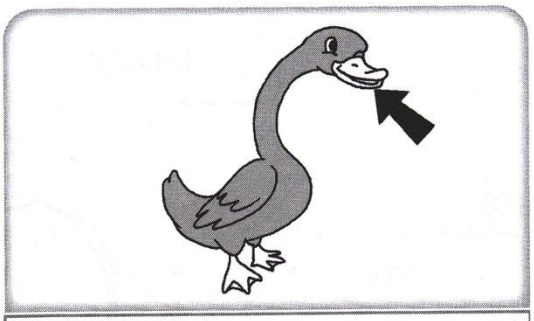

cangkerang | sesungut | paruh | sisik | tanduk | belalai

-SOALAN TAMAT-